Name _____ Date _____

Honors Physics Kinematics WS #11H

Period _____ Mrs. Nadworny

Motion Graph Review

Directions: Solve the following problems using the GUESS method. Show all work clearly.

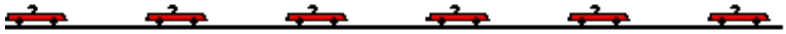

- What type of motion is depicted above?

Position vs. Time Graph

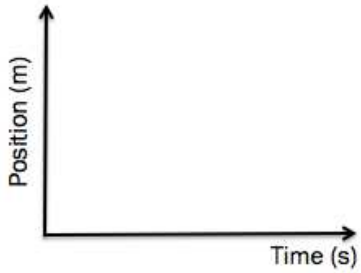

Velocity vs. Time Graph

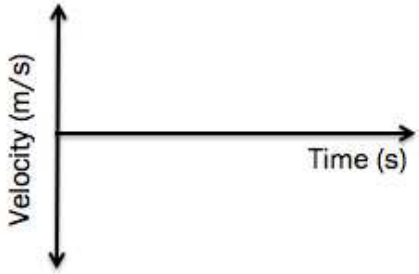

Acceleration vs. Time Graph

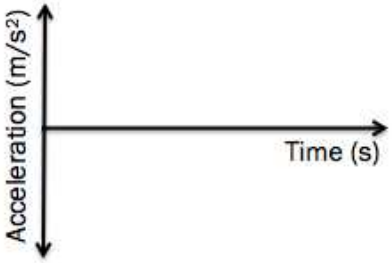

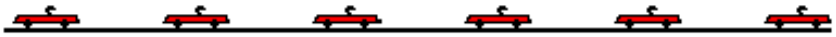

- What type of motion is depicted above?

Position vs. Time Graph

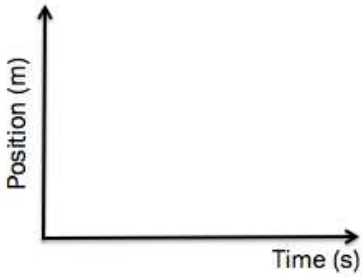

Velocity vs. Time Graph

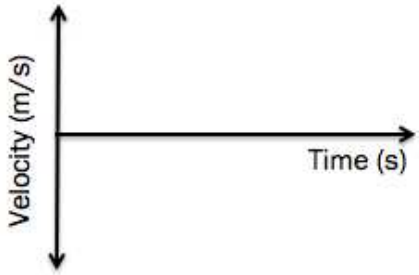

Acceleration vs. Time Graph

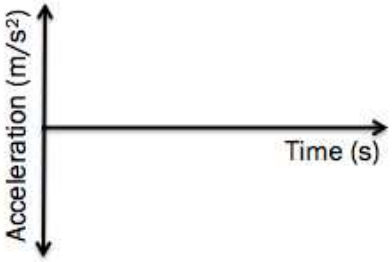

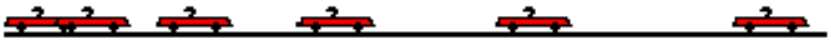

- What type of motion is depicted above?

Position vs. Time Graph

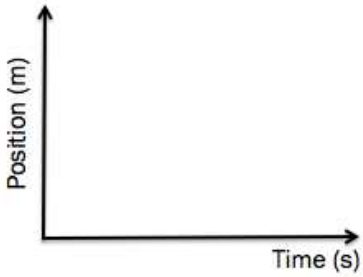

Velocity vs. Time Graph

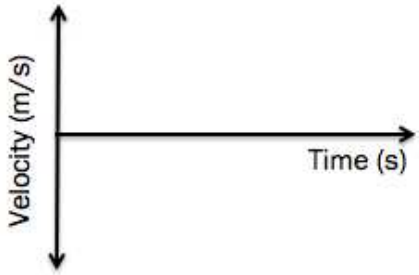

Acceleration vs. Time Graph

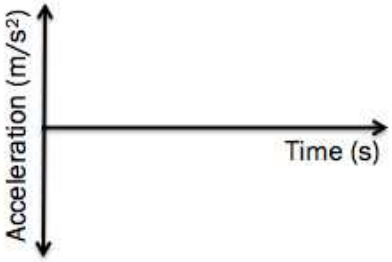

Continued on next page

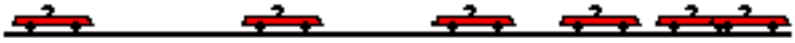

- What type of motion is depicted above?

Position vs. Time Graph

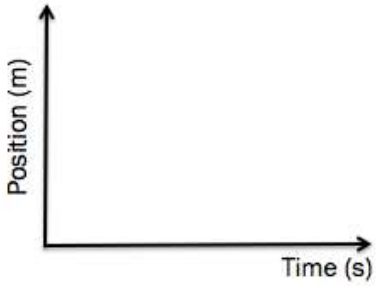

Velocity vs. Time Graph

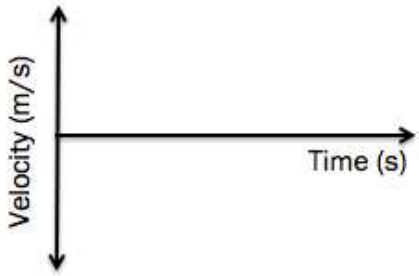

Acceleration vs. Time Graph

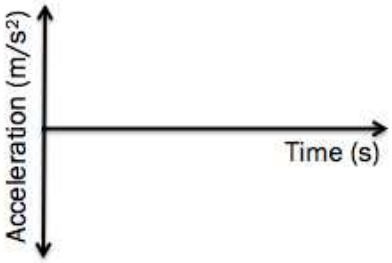

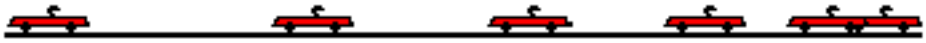

- What type of motion is depicted above?

Position vs. Time Graph

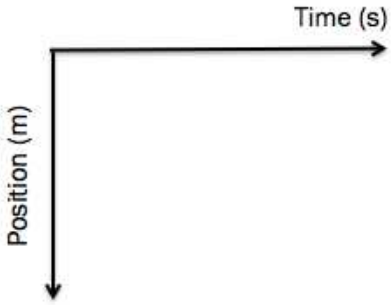

Velocity vs. Time Graph

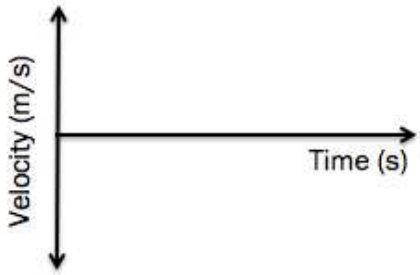

Acceleration vs. Time Graph

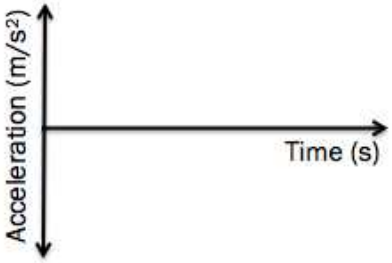

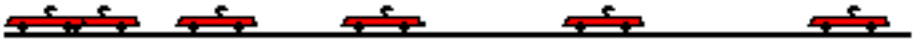

- What type of motion is depicted above?

Position vs. Time Graph

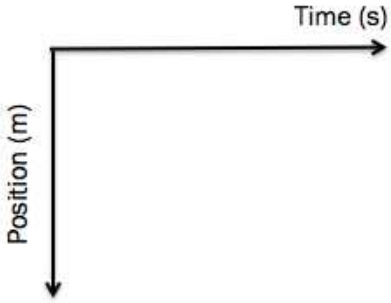

Velocity vs. Time Graph

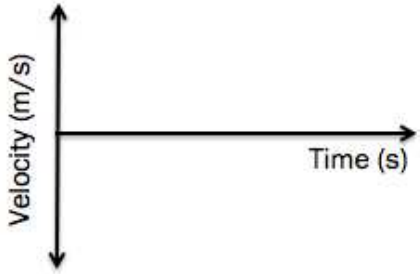

Acceleration vs. Time Graph

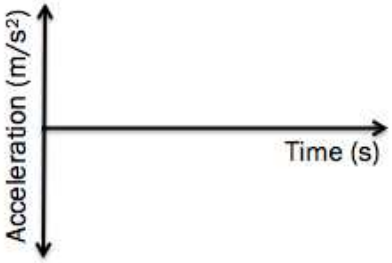